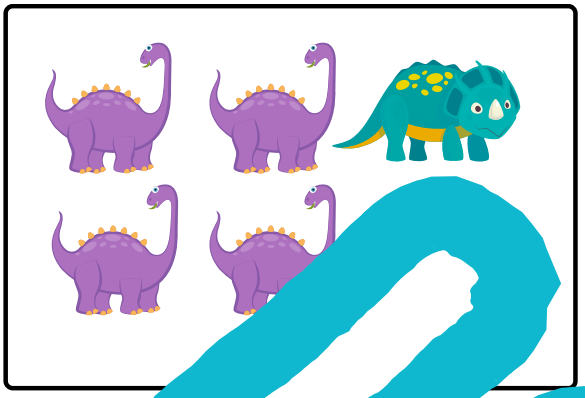

□ + □ + □ = □

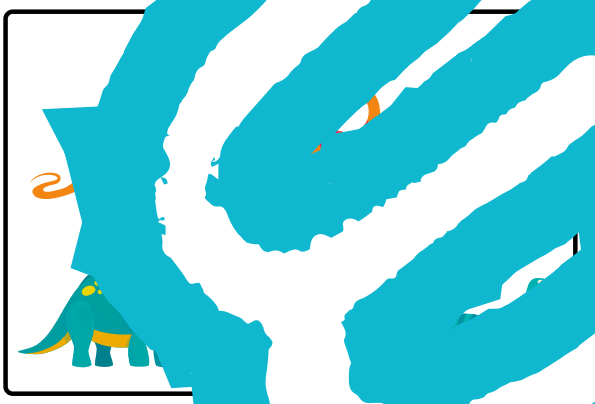

□ + □ = □

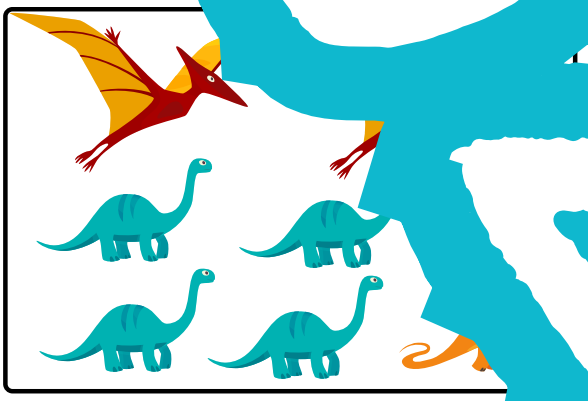

□ □

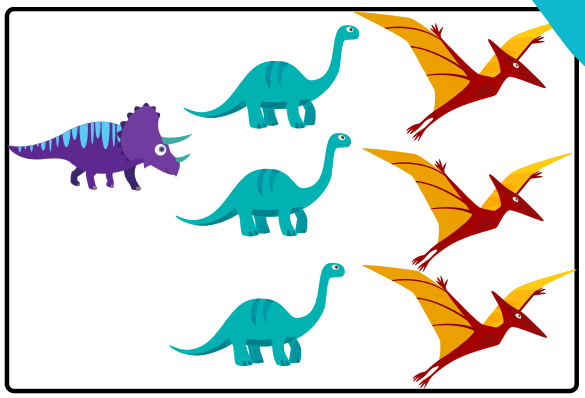

□

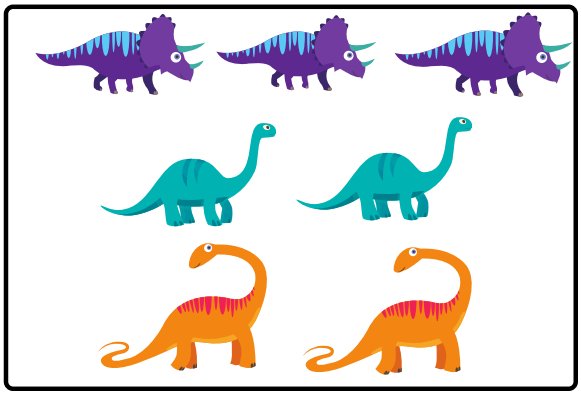

□ + □ = □